Lab_btree : Belligerent B-trees
Week #9 – March 13 - 15, 2019

Welcome to Lab B-tree!
Course Website: https://courses.engr.illinois.edu/cs225/sp2019/assignments/

Overview
In lecture, we saw that AVLs are efficient and useful when we need to keep our data ordered. However, the downside is that the amount of the data we can store in an AVL tree is bounded by the size of main memory. When we have a large amount of data, we may not be able to load it all in the main memory. In this case, we want to use B-trees. B-trees are a versatile tree-based data structure, typically used to store large amounts of data in disks.

B-tree of Order m:
Rules of a B-tree of order **m**:

- All keys within a node are ordered.
- All non-leaf nodes have one **more child than keys**.
- Root can have: **[2, m] children and [1, m-1] keys**
- All other internal nodes have **[ceil(m/2), m] children**.
- All non-root nodes have **[ceil(m/2)-1, m-1] keys.**

Exercise 1.1: What are the possible values of **m** if the following BTree is of order **m**?

```
            _______17_______
           /                \
     __4_____9__           _30_______41__
    /     |     \         /      |       \
  1 3    6 8    10     24 25    33 35    56 80
```

```
To get our lower bound, we look at the nodes with
most children or most elements. We see that we have 2
nodes that have 3 children, and the most elements in
a node is 2. Thus we need m to be at least 3
otherwise the nodes with 3 children/2 elements will
not be legal.
To get our higher bound, we look at the node(s) with
the least number of elements/children. In our
example, we have a node with only 1 element (10),
thus we need ceil(m/2)-1 <= 1. M=3 and m=4 both
satisfy this condition, but m=5 makes ceil(5/2)-1 = 2
> 1, thus we can't have m=5!
In conclusion:
m = 3 or 4
```

Exercise 1.2: Which B-tree is a valid B-tree? (**there is only one valid!**) Why are the others invalid (what rules do they break)?

```
    _C I_          _C E_            _D I_           _C F_
   /  |  \        /  |  \          /  |  \         /  |  \
AB   F   JK    AB   D   FGHI     B   F   J M    AB  DE  GHI
    / \                         / \ / \   | \
   DE GH                       A  C E GH  KL N
```

```
From left to right:
   1) INVALID: all leaf nodes must be on the same
      level.
   2) INVALID: since there is a node with 4 elements
      EFHI, m >= 5, but then the minimum number of
      elements is ceil(5/2)-1 = 2, so we can't have a
      node with just one element D.
   3) INVALID: node JM MUST have exactly 3 children,
      not 2.
   4) VALID: can be a B-tree of order m=4 or m=5.
```

Inserting Into a B-tree
Recall from lecture:

1. Always insert the new element into a leaf node.
2. If we have an ***overflow*** in a node after insertion; meaning it has more than the maximum number of elements allowed: we must ***split*** the node by throwing up the middle element to the parent node.

Given the B-tree below: we want to insert the following elements in this order **[16, 17, 18, 19, 20]**

```
            ____________21_____________
           /                           \
     __4_____9__ _12_                 _30_______41__
    /     |     \    \               /      |       \
  1 3    6 8   10 11   13 14 15   24 25    33 35   56 80 82
```

Exercise 2: Suppose the B-tree above is of **order 5**, how will it look after inserting the elements? How many splits were performed?

```
                 ________________12 21_____________
                /                 |                \
   _4__9___                  ____15 18__        This branch
  /   |    \            /      |     \          same as before
1 3   6 8 10 11   13 14   16 17   19 20
```

3 splits were performed

B-tree Class Implementation:

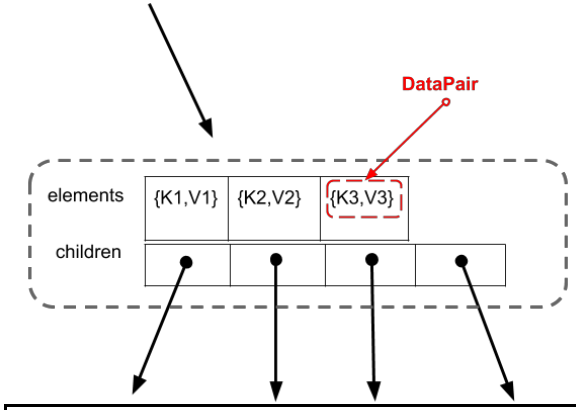

This part of the worksheet will provide an overview of the code structure of the **btree** class you will implement in the coding part of this lab. Each element in a **btree** is of type **DataPair**. Elements are ordered in the **btree** nodes according to the **key** in the DataPair. Each **BtreeNode** has one boolean member variable **is_leaf**, and two vectors: **elements** and **children**. Visually, a **BTreeNode** will look like:

Exercise 3.1: Let **K1 = 1, K2 = 5**, and **K3 = 10** in the above illustration of a BTreeNode. Suppose we are searching for the element with key = 7, which **child pointer** in the BTreeNode should we follow? Give its index in the **children** vector.

```
index 2 in children vector:
5 < 7 < 10,
So we need child between 5 and 10:
(1 is index of 5 and since 5 < 7 we need child on
the right side of the 5, thus index 2)
```

Exercise 3.2:

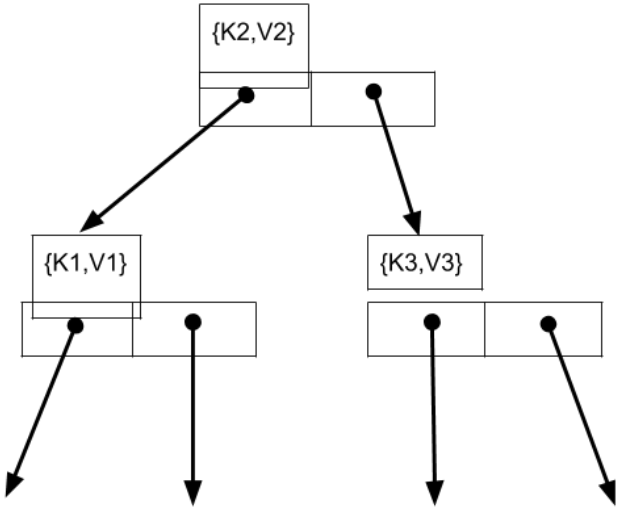

Suppose we need to split the BTreeNode above (so we will throw up the element **{K2, V2}**), how would we split the children vector between the newly created BTreeNodes after the split? Draw the resulting BTreeNodes after the split:

```
Index of {k2 V2} elem is i = 1,

Parent node:
elements [{k2,V2}]
Children vector of size 2, pointing to children 1
and 2:
1. Elements= [{k1,V1}]
   Children= frist two elements of the previous
children vector
2. elements= [{k3,V3}]
   Children= last two elements of the previous
children vector
```

As your TA and CAs, we're here to help with your programming for the rest of this lab section! ☺